NAME _____ DATE _____

SIMPLE FRACTIONS

Which shape matches the fraction.

Example:

Which shape matches the fraction 1/2?

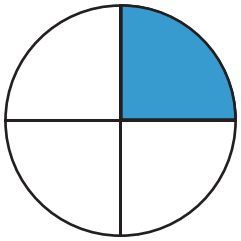

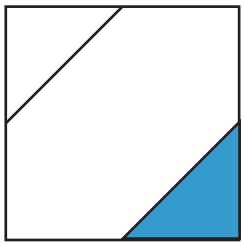

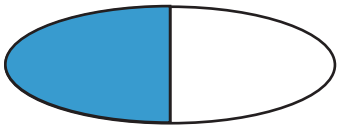

1. Which shape matches the fraction 1/3?

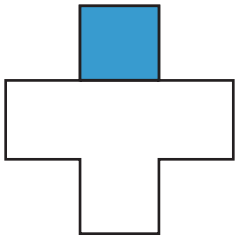

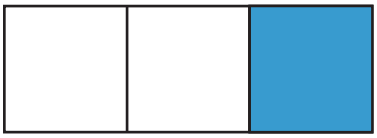

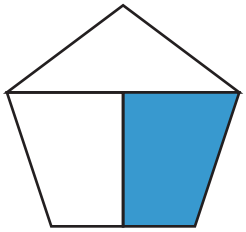

2. Which shape matches the fraction 1/4?

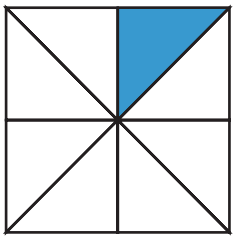

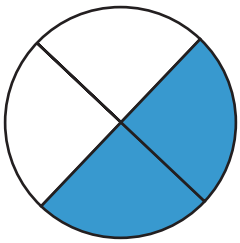

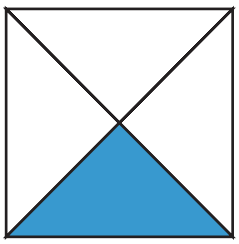

3. Which shape matches the fraction 1/5?

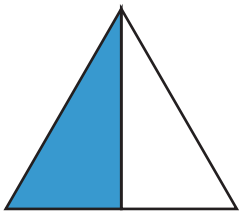

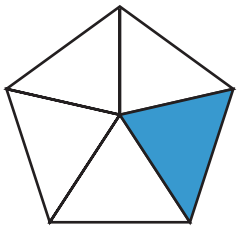

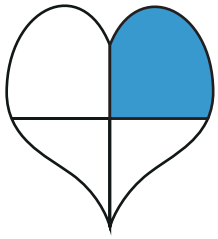

edubuzzkids.com © 2013. All Rights Reserved.